10.3 Kites
Pre-AP Geometry

Name _____

Period _____ Date _____

EXPLORE/EXPLAIN

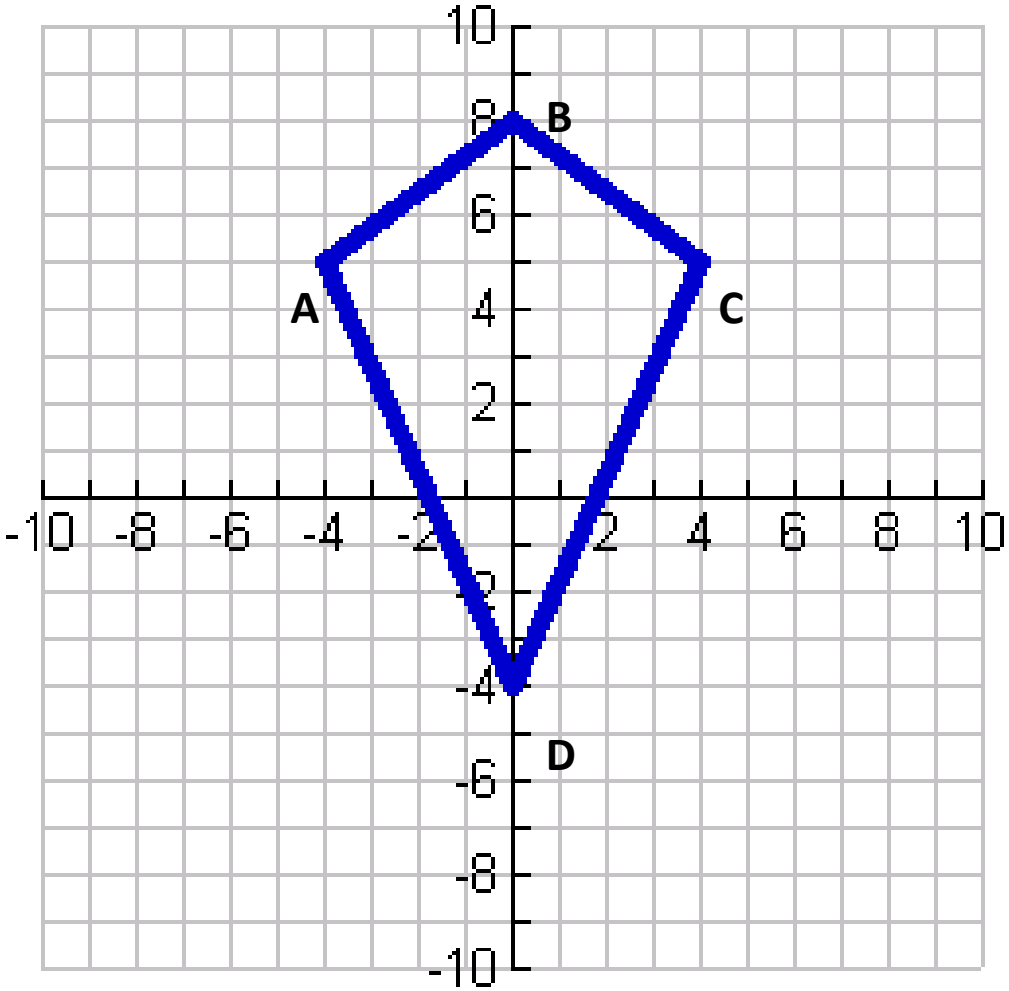

Directions: Use the grid and kite provided to discover the properties of a kite. Remember to find the length of each side and each diagonal. Also find the measure of each angle including those created by the diagonals. **WRITE ALL MEASUREMENTS ON THE DIAGRAM**

Properties Discovered

Find the variables.

1.

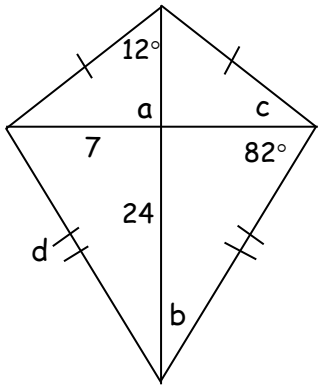

a = _____

b = _____

c = _____

d = _____

2.

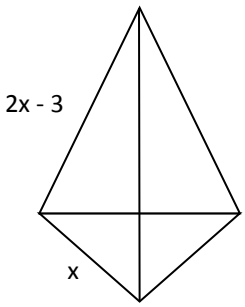

Perimeter of kite = 66

3.

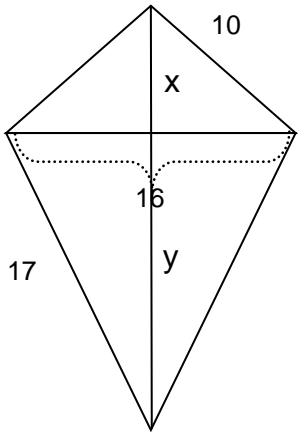