Geometric Probability
Pre-AP Geometry

Name _____
Period _____ Date _____

Must show all work for full credit!! Leave answers as simplified fractions.

Find the probability that a randomly chosen point in each of the following figures lies in the shaded region. Write the probability as a percent.

1.

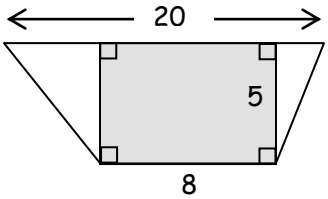

2.

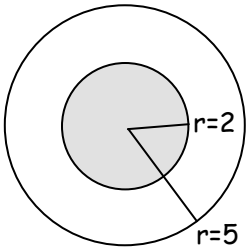

3.

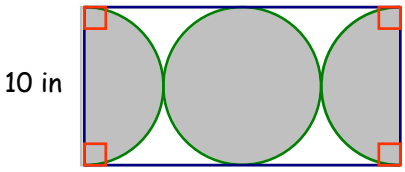

4.

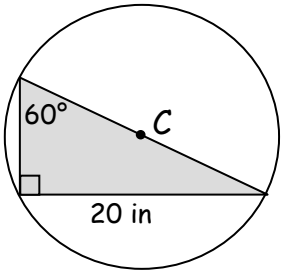