7.3-7.7 EXPLAIN WS

Name _____

Triangle Congruency Summary

1. List the 5 ways that we are able to guarantee triangle congruence

   a. _____

   b. _____

   c. _____

   d. _____

   e. _____

2. List two ways that will not guarantee triangle congruence

   a. _____

   b. _____

3. Describe in words and mark on the picture what each of the following mean…

SSS	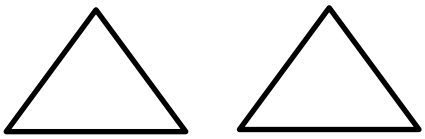
SAS	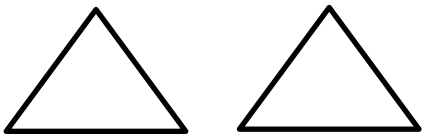
ASA	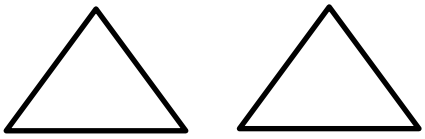
AAS	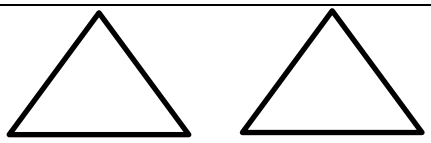
HL	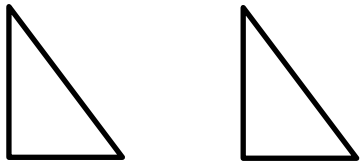